Word Addition and Subtraction (within 20)

Name:

Solve each problem.

1) Frank owned three video games. For his birthday he got three more. How many games did Frank have total?

2) A pet store had three birds that talked and two that didn't. How many birds did the pet store have total?

3) Roger walked seven miles on Monday and two more on Tuesday. How many miles did Roger walk?

4) Tiffany drank seven bottles of water in the morning and three in the afternoon. How many bottles did Tiffany drink total?

5) Victor had eight dollars saved up. After doing some chores his mother gave him another three dollars. How much money does he have total?

6) Will collected eight seashells from the beach on Monday and four more on Tuesday. How many seashells did Will collect all together?

7) A fast food restaurant sold eight small hotdogs and four large hotdogs. How many hotdogs did they sell total?

8) Adam has eleven shirts. Later he bought seven more shirts. How many shirts does Adam have total?

9) There were seven people on the bus. At the next stop five more people got on the bus. How many people are there on the bus now?

10) A clown gave away five balloons to girls and four balloons to boys. How many balloons did he give away total?

11) In the first half of a basketball game Jerry scored fifteen points. In the second half he scored four points. How many points did he score total?

12) Maria had nine pounds of flour. If she bought another nine pounds, how many pounds would she have total?

Answers

1. _____
2. _____
3. _____
4. _____
5. _____
6. _____
7. _____
8. _____
9. _____
10. _____
11. _____
12. _____

1-10	92	83	75	67	58	50	42	33	25	17
11-12	8	0								

Word Addition and Subtraction (within 20) Name: **Answer Key**

Solve each problem.

1) Frank owned three video games. For his birthday he got three more. How many games did Frank have total? Add To (Result Unknown)

2) A pet store had three birds that talked and two that didn't. How many birds did the pet store have total? Add To (Result Unknown)

3) Roger walked seven miles on Monday and two more on Tuesday. How many miles did Roger walk? Add To (Result Unknown)

4) Tiffany drank seven bottles of water in the morning and three in the afternoon. How many bottles did Tiffany drink total? Add To (Result Unknown)

5) Victor had eight dollars saved up. After doing some chores his mother gave him another three dollars. How much money does he have total? Add To (Result Unknown)

6) Will collected eight seashells from the beach on Monday and four more on Tuesday. How many seashells did Will collect all together? Add To (Result Unknown)

7) A fast food restaurant sold eight small hotdogs and four large hotdogs. How many hotdogs did they sell total? Add To (Result Unknown)

8) Adam has eleven shirts. Later he bought seven more shirts. How many shirts does Adam have total? Add To (Result Unknown)

9) There were seven people on the bus. At the next stop five more people got on the bus. How many people are there on the bus now? Add To (Result Unknown)

10) A clown gave away five balloons to girls and four balloons to boys. How many balloons did he give away total? Add To (Result Unknown)

11) In the first half of a basketball game Jerry scored fifteen points. In the second half he scored four points. How many points did he score total? Add To (Result Unknown)

12) Maria had nine pounds of flour. If she bought another nine pounds, how many pounds would she have total? Add To (Result Unknown)

Answers

1. 6
2. 5
3. 9
4. 10
5. 11
6. 12
7. 12
8. 18
9. 12
10. 9
11. 19
12. 18

1-10	92	83	75	67	58	50	42	33	25	17
11-12	8	0								

Word Addition and Subtraction (within 20)

Name:

Solve each problem.

6	11	9	9	12
5	12	18	10	12

1) Frank owned three video games. For his birthday he got three more. How many games did Frank have total?

2) A pet store had three birds that talked and two that didn't. How many birds did the pet store have total?

3) Roger walked seven miles on Monday and two more on Tuesday. How many miles did Roger walk?

4) Tiffany drank seven bottles of water in the morning and three in the afternoon. How many bottles did Tiffany drink total?

5) Victor had eight dollars saved up. After doing some chores his mother gave him another three dollars. How much money does he have total?

6) Will collected eight seashells from the beach on Monday and four more on Tuesday. How many seashells did Will collect all together?

7) A fast food restaurant sold eight small hotdogs and four large hotdogs. How many hotdogs did they sell total?

8) Adam has eleven shirts. Later he bought seven more shirts. How many shirts does Adam have total?

9) There were seven people on the bus. At the next stop five more people got on the bus. How many people are there on the bus now?

10) A clown gave away five balloons to girls and four balloons to boys. How many balloons did he give away total?

Answers

1. _____
2. _____
3. _____
4. _____
5. _____
6. _____
7. _____
8. _____
9. _____
10. _____

1-10	90	80	70	60	50	40	30	20	10	0

Word Addition and Subtraction (within 20)

Name:

Solve each problem.

1) Janet had seven pencils in her desk and four more in her backpack. How many did she have total?

2) A pet store had five kittens. If they got another three kittens, how many would they have total?

3) Mike was packing up his old toys. He filled six boxes with action figures and two boxes with old games. How many boxes did he pack total?

4) Billy collected eight seashells from the beach on Monday and seven more on Tuesday. How many seashells did Billy collect all together?

5) Gwen had ten pieces of candy. Her friend gave her eight more pieces. How many pieces of candy did Gwen have total?

6) A store sold ten cold drinks and four hot drinks. How many drinks did they sell total?

7) Oliver owned seven video games. For his birthday he got six more. How many games did Oliver have total?

8) A grocery store had eight bottles of regular soda and three bottles of diet soda. How many bottles did they have total?

9) Isabel had sixteen DS games. If she bought two more games, how many would she have total?

10) For Halloween Roger got four pounds of candy and Olivia got two pounds of candy. What is the combined weight they received?

11) Maria drank eleven bottles of water in the morning and seven in the afternoon. How many bottles did Maria drink total?

12) Haley spent eight minutes drawing at school and seven minutes drawing at home. How many minutes total did she spend drawing?

Answers

1. _____
2. _____
3. _____
4. _____
5. _____
6. _____
7. _____
8. _____
9. _____
10. _____
11. _____
12. _____

1-10	92	83	75	67	58	50	42	33	25	17
11-12	8	0								

Word Addition and Subtraction (within 20) Name: **Answer Key**

Solve each problem.

1) Janet had seven pencils in her desk and four more in her backpack. How many did she have total? Add To (Result Unknown)

2) A pet store had five kittens. If they got another three kittens, how many would they have total? Add To (Result Unknown)

3) Mike was packing up his old toys. He filled six boxes with action figures and two boxes with old games. How many boxes did he pack total? Add To (Result Unknown)

4) Billy collected eight seashells from the beach on Monday and seven more on Tuesday. How many seashells did Billy collect all together? Add To (Result Unknown)

5) Gwen had ten pieces of candy. Her friend gave her eight more pieces. How many pieces of candy did Gwen have total? Add To (Result Unknown)

6) A store sold ten cold drinks and four hot drinks. How many drinks did they sell total? Add To (Result Unknown)

7) Oliver owned seven video games. For his birthday he got six more. How many games did Oliver have total? Add To (Result Unknown)

8) A grocery store had eight bottles of regular soda and three bottles of diet soda. How many bottles did they have total? Add To (Result Unknown)

9) Isabel had sixteen DS games. If she bought two more games, how many would she have total? Add To (Result Unknown)

10) For Halloween Roger got four pounds of candy and Olivia got two pounds of candy. What is the combined weight they received? Add To (Result Unknown)

11) Maria drank eleven bottles of water in the morning and seven in the afternoon. How many bottles did Maria drink total? Add To (Result Unknown)

12) Haley spent eight minutes drawing at school and seven minutes drawing at home. How many minutes total did she spend drawing? Add To (Result Unknown)

Answers

1. **11**
2. **8**
3. **8**
4. **15**
5. **18**
6. **14**
7. **13**
8. **11**
9. **18**
10. **6**
11. **18**
12. **15**

1-10	92	83	75	67	58	50	42	33	25	17
11-12	8	0								

Word Addition and Subtraction (within 20)

Name:

Solve each problem.

13	8	18	8	11
18	6	14	11	15

1) Janet had seven pencils in her desk and four more in her backpack. How many did she have total?

2) A pet store had five kittens. If they got another three kittens, how many would they have total?

3) Mike was packing up his old toys. He filled six boxes with action figures and two boxes with old games. How many boxes did he pack total?

4) Billy collected eight seashells from the beach on Monday and seven more on Tuesday. How many seashells did Billy collect all together?

5) Gwen had ten pieces of candy. Her friend gave her eight more pieces. How many pieces of candy did Gwen have total?

6) A store sold ten cold drinks and four hot drinks. How many drinks did they sell total?

7) Oliver owned seven video games. For his birthday he got six more. How many games did Oliver have total?

8) A grocery store had eight bottles of regular soda and three bottles of diet soda. How many bottles did they have total?

9) Isabel had sixteen DS games. If she bought two more games, how many would she have total?

10) For Halloween Roger got four pounds of candy and Olivia got two pounds of candy. What is the combined weight they received?

Answers

1. _____
2. _____
3. _____
4. _____
5. _____
6. _____
7. _____
8. _____
9. _____
10. _____

1-10	90	80	70	60	50	40	30	20	10	0

Word Addition and Subtraction (within 20)

Name:

Solve each problem.

1) On Facebook Rachel had thirteen photos of her friends and three photos of her family. How many photos did she have total?

2) While playing a game Oliver had twelve points. If he scored another four points, how many points would he have total?

3) Isabel had three pencils in her desk and two more in her backpack. How many did she have total?

4) Luke walked fifteen miles on Monday and four more on Tuesday. How many miles did Luke walk?

5) Adam owned nine video games. For his birthday he got three more. How many games did Adam have total?

6) Henry was packing up his old toys. He filled six boxes with action figures and two boxes with old games. How many boxes did he pack total?

7) A store sold nine cold drinks and three hot drinks. How many drinks did they sell total?

8) A clown gave away ten balloons to girls and six balloons to boys. How many balloons did he give away total?

9) For a party Cody spent five dollars on food and four dollars on drinks. How much did Cody spend total?

10) In the first half of a basketball game Ned scored thirteen points. In the second half he scored two points. How many points did he score total?

11) Faye picked up seven pieces of paper from the floor. If Roger picked up two pieces, how many did they pick up total?

12) There were four people in line at lunch when four more got in line. How many people were there total in line?

Answers

1. _____
2. _____
3. _____
4. _____
5. _____
6. _____
7. _____
8. _____
9. _____
10. _____
11. _____
12. _____

1-10	92	83	75	67	58	50	42	33	25	17
11-12	8	0								

Word Addition and Subtraction (within 20) Name: **Answer Key**

Solve each problem.

1) On Facebook Rachel had thirteen photos of her friends and three photos of her family. How many photos did she have total? Add To (Result Unknown)

2) While playing a game Oliver had twelve points. If he scored another four points, how many points would he have total? Add To (Result Unknown)

3) Isabel had three pencils in her desk and two more in her backpack. How many did she have total? Add To (Result Unknown)

4) Luke walked fifteen miles on Monday and four more on Tuesday. How many miles did Luke walk? Add To (Result Unknown)

5) Adam owned nine video games. For his birthday he got three more. How many games did Adam have total? Add To (Result Unknown)

6) Henry was packing up his old toys. He filled six boxes with action figures and two boxes with old games. How many boxes did he pack total? Add To (Result Unknown)

7) A store sold nine cold drinks and three hot drinks. How many drinks did they sell total? Add To (Result Unknown)

8) A clown gave away ten balloons to girls and six balloons to boys. How many balloons did he give away total? Add To (Result Unknown)

9) For a party Cody spent five dollars on food and four dollars on drinks. How much did Cody spend total? Add To (Result Unknown)

10) In the first half of a basketball game Ned scored thirteen points. In the second half he scored two points. How many points did he score total? Add To (Result Unknown)

11) Faye picked up seven pieces of paper from the floor. If Roger picked up two pieces, how many did they pick up total? Add To (Result Unknown)

12) There were four people in line at lunch when four more got in line. How many people were there total in line? Add To (Result Unknown)

Answers

1. 16
2. 16
3. 5
4. 19
5. 12
6. 8
7. 12
8. 16
9. 9
10. 15
11. 9
12. 8

1-10	92	83	75	67	58	50	42	33	25	17
11-12	8	0								

Word Addition and Subtraction (within 20) Name:

Solve each problem.

9	8	12	12	19
16	15	16	5	16

1) On Facebook Rachel had thirteen photos of her friends and three photos of her family. How many photos did she have total?

2) While playing a game Oliver had twelve points. If he scored another four points, how many points would he have total?

3) Isabel had three pencils in her desk and two more in her backpack. How many did she have total?

4) Luke walked fifteen miles on Monday and four more on Tuesday. How many miles did Luke walk?

5) Adam owned nine video games. For his birthday he got three more. How many games did Adam have total?

6) Henry was packing up his old toys. He filled six boxes with action figures and two boxes with old games. How many boxes did he pack total?

7) A store sold nine cold drinks and three hot drinks. How many drinks did they sell total?

8) A clown gave away ten balloons to girls and six balloons to boys. How many balloons did he give away total?

9) For a party Cody spent five dollars on food and four dollars on drinks. How much did Cody spend total?

10) In the first half of a basketball game Ned scored thirteen points. In the second half he scored two points. How many points did he score total?

Answers

1. _____
2. _____
3. _____
4. _____
5. _____
6. _____
7. _____
8. _____
9. _____
10. _____

1-10	90	80	70	60	50	40	30	20	10	0

Word Addition and Subtraction (within 20)

Name:

Solve each problem.

1) Frank was playing basketball with his friend. Frank scored nine points and his friend scored three points. How many points did they score total?

2) While playing a game Oliver had eleven points. If he scored another six points, how many points would he have total?

3) Jerry walked eight miles on Monday and four more on Tuesday. How many miles did Jerry walk?

4) Lana had fourteen DS games. If she bought four more games, how many would she have total?

5) Carol had eight pounds of flour. If she bought another eight pounds, how many pounds would she have total?

6) Amy picked up four pieces of paper from the floor. If Henry picked up two pieces, how many did they pick up total?

7) Nancy had eleven pencils in her desk and two more in her backpack. How many did she have total?

8) Emily spent nine minutes drawing at school and six minutes drawing at home. How many minutes total did she spend drawing?

9) Cody was packing up his old toys. He filled nine boxes with action figures and four boxes with old games. How many boxes did he pack total?

10) A farmer planted seven seeds on Wednesday and another six seeds on Thursday. How many seeds did he plant total?

11) Roger had $4. For his allowance he got another $3. How much money does he have total?

12) Robin had seven books. If she bought eight more at a yard sale how many would she have total?

Answers

1. _____
2. _____
3. _____
4. _____
5. _____
6. _____
7. _____
8. _____
9. _____
10. _____
11. _____
12. _____

1-10	92	83	75	67	58	50	42	33	25	17
11-12	8	0								

Word Addition and Subtraction (within 20) Name: **Answer Key**

Solve each problem.

1) Frank was playing basketball with his friend. Frank scored nine points and his friend scored three points. How many points did they score total? — Add To (Result Unknown)

2) While playing a game Oliver had eleven points. If he scored another six points, how many points would he have total? — Add To (Result Unknown)

3) Jerry walked eight miles on Monday and four more on Tuesday. How many miles did Jerry walk? — Add To (Result Unknown)

4) Lana had fourteen DS games. If she bought four more games, how many would she have total? — Add To (Result Unknown)

5) Carol had eight pounds of flour. If she bought another eight pounds, how many pounds would she have total? — Add To (Result Unknown)

6) Amy picked up four pieces of paper from the floor. If Henry picked up two pieces, how many did they pick up total? — Add To (Result Unknown)

7) Nancy had eleven pencils in her desk and two more in her backpack. How many did she have total? — Add To (Result Unknown)

8) Emily spent nine minutes drawing at school and six minutes drawing at home. How many minutes total did she spend drawing? — Add To (Result Unknown)

9) Cody was packing up his old toys. He filled nine boxes with action figures and four boxes with old games. How many boxes did he pack total? — Add To (Result Unknown)

10) A farmer planted seven seeds on Wednesday and another six seeds on Thursday. How many seeds did he plant total? — Add To (Result Unknown)

11) Roger had $4. For his allowance he got another $3. How much money does he have total? — Add To (Result Unknown)

12) Robin had seven books. If she bought eight more at a yard sale how many would she have total? — Add To (Result Unknown)

Answers

1. 12
2. 17
3. 12
4. 18
5. 16
6. 6
7. 13
8. 15
9. 13
10. 13
11. 7
12. 15

1-10	92	83	75	67	58	50	42	33	25	17
11-12	8	0								

Word Addition and Subtraction (within 20)

Name:

Solve each problem.

17	15	6	13	13
12	16	13	18	12

1) Frank was playing basketball with his friend. Frank scored nine points and his friend scored three points. How many points did they score total?

2) While playing a game Oliver had eleven points. If he scored another six points, how many points would he have total?

3) Jerry walked eight miles on Monday and four more on Tuesday. How many miles did Jerry walk?

4) Lana had fourteen DS games. If she bought four more games, how many would she have total?

5) Carol had eight pounds of flour. If she bought another eight pounds, how many pounds would she have total?

6) Amy picked up four pieces of paper from the floor. If Henry picked up two pieces, how many did they pick up total?

7) Nancy had eleven pencils in her desk and two more in her backpack. How many did she have total?

8) Emily spent nine minutes drawing at school and six minutes drawing at home. How many minutes total did she spend drawing?

9) Cody was packing up his old toys. He filled nine boxes with action figures and four boxes with old games. How many boxes did he pack total?

10) A farmer planted seven seeds on Wednesday and another six seeds on Thursday. How many seeds did he plant total?

Answers

1. _____
2. _____
3. _____
4. _____
5. _____
6. _____
7. _____
8. _____
9. _____
10. _____

1-10	90	80	70	60	50	40	30	20	10	0

Word Addition and Subtraction (within 20)

Name:

Solve each problem.

1) Olivia had eleven pencils in her desk and five more in her backpack. How many did she have total?

2) Roger owned ten video games. For his birthday he got seven more. How many games did Roger have total?

3) A store sold six cold drinks and three hot drinks. How many drinks did they sell total?

4) A pet store had five kittens. If they got another three kittens, how many would they have total?

5) A grocery store had fourteen bottles of regular soda and two bottles of diet soda. How many bottles did they have total?

6) For Halloween Jerry got nine pounds of candy and Robin got five pounds of candy. What is the combined weight they received?

7) For a party Mike spent nine dollars on food and two dollars on drinks. How much did Mike spend total?

8) While playing a game Henry had nine points. If he scored another seven points, how many points would he have total?

9) A baker already had nine cakes but made two extra. How many cakes did the baker have total?

10) On Facebook Katie had eleven photos of her friends and two photos of her family. How many photos did she have total?

11) Paige had eight pounds of flour. If she bought another three pounds, how many pounds would she have total?

12) Frank had ten books. During the book fair he bought nine more. How many books did Frank have total?

Answers

1. _____
2. _____
3. _____
4. _____
5. _____
6. _____
7. _____
8. _____
9. _____
10. _____
11. _____
12. _____

1-10	92	83	75	67	58	50	42	33	25	17
11-12	8	0								

Word Addition and Subtraction (within 20) Name: **Answer Key**

Solve each problem.

1) Olivia had eleven pencils in her desk and five more in her backpack. How many did she have total? Add To (Result Unknown)

2) Roger owned ten video games. For his birthday he got seven more. How many games did Roger have total? Add To (Result Unknown)

3) A store sold six cold drinks and three hot drinks. How many drinks did they sell total? Add To (Result Unknown)

4) A pet store had five kittens. If they got another three kittens, how many would they have total? Add To (Result Unknown)

5) A grocery store had fourteen bottles of regular soda and two bottles of diet soda. How many bottles did they have total? Add To (Result Unknown)

6) For Halloween Jerry got nine pounds of candy and Robin got five pounds of candy. What is the combined weight they received? Add To (Result Unknown)

7) For a party Mike spent nine dollars on food and two dollars on drinks. How much did Mike spend total? Add To (Result Unknown)

8) While playing a game Henry had nine points. If he scored another seven points, how many points would he have total? Add To (Result Unknown)

9) A baker already had nine cakes but made two extra. How many cakes did the baker have total? Add To (Result Unknown)

10) On Facebook Katie had eleven photos of her friends and two photos of her family. How many photos did she have total? Add To (Result Unknown)

11) Paige had eight pounds of flour. If she bought another three pounds, how many pounds would she have total? Add To (Result Unknown)

12) Frank had ten books. During the book fair he bought nine more. How many books did Frank have total? Add To (Result Unknown)

Answers

1. 16
2. 17
3. 9
4. 8
5. 16
6. 14
7. 11
8. 16
9. 11
10. 13
11. 11
12. 19

1-10	92	83	75	67	58	50	42	33	25	17
11-12	8	0								

Word Addition and Subtraction (within 20)

Name:

Solve each problem.

14	16	11	9	8
11	16	17	16	13

1) Olivia had eleven pencils in her desk and five more in her backpack. How many did she have total?

2) Roger owned ten video games. For his birthday he got seven more. How many games did Roger have total?

3) A store sold six cold drinks and three hot drinks. How many drinks did they sell total?

4) A pet store had five kittens. If they got another three kittens, how many would they have total?

5) A grocery store had fourteen bottles of regular soda and two bottles of diet soda. How many bottles did they have total?

6) For Halloween Jerry got nine pounds of candy and Robin got five pounds of candy. What is the combined weight they received?

7) For a party Mike spent nine dollars on food and two dollars on drinks. How much did Mike spend total?

8) While playing a game Henry had nine points. If he scored another seven points, how many points would he have total?

9) A baker already had nine cakes but made two extra. How many cakes did the baker have total?

10) On Facebook Katie had eleven photos of her friends and two photos of her family. How many photos did she have total?

Answers

1. _____
2. _____
3. _____
4. _____
5. _____
6. _____
7. _____
8. _____
9. _____
10. _____

1-10	90	80	70	60	50	40	30	20	10	0

Word Addition and Subtraction (within 20)

Name:

Solve each problem.

1) At the zoo Rachel took sixteen pictures. If her sister took another two pictures, how many did they take total?

2) Olivia had ten pieces of candy. Her friend gave her nine more pieces. How many pieces of candy did Olivia have total?

3) A farmer planted five seeds on Wednesday and another three seeds on Thursday. How many seeds did he plant total?

4) A pet store had seven birds that talked and six that didn't. How many birds did the pet store have total?

5) Adam had eleven books. During the book fair he bought two more. How many books did Adam have total?

6) Amy drank eight bottles of water in the morning and five in the afternoon. How many bottles did Amy drink total?

7) Nancy had nine DS games. If she bought seven more games, how many would she have total?

8) Emily had four books. If she bought seven more at a yard sale how many would she have total?

9) Sarah had seven pounds of flour. If she bought another seven pounds, how many pounds would she have total?

10) There were eight people on the bus. At the next stop five more people got on the bus. How many people are there on the bus now?

11) A pet store had nine kittens. If they got another six kittens, how many would they have total?

12) Robin had seven pencils in her desk and three more in her backpack. How many did she have total?

Answers

1. _____
2. _____
3. _____
4. _____
5. _____
6. _____
7. _____
8. _____
9. _____
10. _____
11. _____
12. _____

1-10	92	83	75	67	58	50	42	33	25	17
11-12	8	0								

Word Addition and Subtraction (within 20) Name: **Answer Key**

Solve each problem.

1) At the zoo Rachel took sixteen pictures. If her sister took another two pictures, how many did they take total? Add To (Result Unknown)

2) Olivia had ten pieces of candy. Her friend gave her nine more pieces. How many pieces of candy did Olivia have total? Add To (Result Unknown)

3) A farmer planted five seeds on Wednesday and another three seeds on Thursday. How many seeds did he plant total? Add To (Result Unknown)

4) A pet store had seven birds that talked and six that didn't. How many birds did the pet store have total? Add To (Result Unknown)

5) Adam had eleven books. During the book fair he bought two more. How many books did Adam have total? Add To (Result Unknown)

6) Amy drank eight bottles of water in the morning and five in the afternoon. How many bottles did Amy drink total? Add To (Result Unknown)

7) Nancy had nine DS games. If she bought seven more games, how many would she have total? Add To (Result Unknown)

8) Emily had four books. If she bought seven more at a yard sale how many would she have total? Add To (Result Unknown)

9) Sarah had seven pounds of flour. If she bought another seven pounds, how many pounds would she have total? Add To (Result Unknown)

10) There were eight people on the bus. At the next stop five more people got on the bus. How many people are there on the bus now? Add To (Result Unknown)

11) A pet store had nine kittens. If they got another six kittens, how many would they have total? Add To (Result Unknown)

12) Robin had seven pencils in her desk and three more in her backpack. How many did she have total? Add To (Result Unknown)

Answers

1. 18
2. 19
3. 8
4. 13
5. 13
6. 13
7. 16
8. 11
9. 14
10. 13
11. 15
12. 10

1-10	92	83	75	67	58	50	42	33	25	17
11-12	8	0								

Word Addition and Subtraction (within 20)

Name:

Solve each problem.

13	13	13	11	14
16	18	13	19	8

1) At the zoo Rachel took sixteen pictures. If her sister took another two pictures, how many did they take total?

2) Olivia had ten pieces of candy. Her friend gave her nine more pieces. How many pieces of candy did Olivia have total?

3) A farmer planted five seeds on Wednesday and another three seeds on Thursday. How many seeds did he plant total?

4) A pet store had seven birds that talked and six that didn't. How many birds did the pet store have total?

5) Adam had eleven books. During the book fair he bought two more. How many books did Adam have total?

6) Amy drank eight bottles of water in the morning and five in the afternoon. How many bottles did Amy drink total?

7) Nancy had nine DS games. If she bought seven more games, how many would she have total?

8) Emily had four books. If she bought seven more at a yard sale how many would she have total?

9) Sarah had seven pounds of flour. If she bought another seven pounds, how many pounds would she have total?

10) There were eight people on the bus. At the next stop five more people got on the bus. How many people are there on the bus now?

Answers

1. _____
2. _____
3. _____
4. _____
5. _____
6. _____
7. _____
8. _____
9. _____
10. _____

1-10	90	80	70	60	50	40	30	20	10	0

Word Addition and Subtraction (within 20)

Name:

Solve each problem.

1) Vanessa had six books. If she bought eight more at a yard sale how many would she have total?

2) Haley had six DS games. If she bought two more games, how many would she have total?

3) For a party Billy spent eleven dollars on food and five dollars on drinks. How much did Billy spend total?

4) Edward owned nine video games. For his birthday he got five more. How many games did Edward have total?

5) Rachel received fourteen text messages before noon and another three after noon. How many text messages did Rachel receive total?

6) Emily had fifteen pounds of flour. If she bought another four pounds, how many pounds would she have total?

7) While playing a game Mike had fourteen points. If he scored another two points, how many points would he have total?

8) At the zoo Faye took six pictures. If her sister took another six pictures, how many did they take total?

9) Will has ten shirts. Later he bought seven more shirts. How many shirts does Will have total?

10) A clown gave away eight balloons to girls and five balloons to boys. How many balloons did he give away total?

11) A farmer planted nine seeds on Wednesday and another two seeds on Thursday. How many seeds did he plant total?

12) For Halloween Ned got five pounds of candy and Debby got two pounds of candy. What is the combined weight they received?

Answers

1. _____
2. _____
3. _____
4. _____
5. _____
6. _____
7. _____
8. _____
9. _____
10. _____
11. _____
12. _____

1-10	92	83	75	67	58	50	42	33	25	17
11-12	8	0								

Word Addition and Subtraction (within 20) Name: **Answer Key**

Solve each problem.

1) Vanessa had six books. If she bought eight more at a yard sale how many would she have total? Add To (Result Unknown)

2) Haley had six DS games. If she bought two more games, how many would she have total? Add To (Result Unknown)

3) For a party Billy spent eleven dollars on food and five dollars on drinks. How much did Billy spend total? Add To (Result Unknown)

4) Edward owned nine video games. For his birthday he got five more. How many games did Edward have total? Add To (Result Unknown)

5) Rachel received fourteen text messages before noon and another three after noon. How many text messages did Rachel receive total? Add To (Result Unknown)

6) Emily had fifteen pounds of flour. If she bought another four pounds, how many pounds would she have total? Add To (Result Unknown)

7) While playing a game Mike had fourteen points. If he scored another two points, how many points would he have total? Add To (Result Unknown)

8) At the zoo Faye took six pictures. If her sister took another six pictures, how many did they take total? Add To (Result Unknown)

9) Will has ten shirts. Later he bought seven more shirts. How many shirts does Will have total? Add To (Result Unknown)

10) A clown gave away eight balloons to girls and five balloons to boys. How many balloons did he give away total? Add To (Result Unknown)

11) A farmer planted nine seeds on Wednesday and another two seeds on Thursday. How many seeds did he plant total? Add To (Result Unknown)

12) For Halloween Ned got five pounds of candy and Debby got two pounds of candy. What is the combined weight they received? Add To (Result Unknown)

Answers

1. 14
2. 8
3. 16
4. 14
5. 17
6. 19
7. 16
8. 12
9. 17
10. 13
11. 11
12. 7

1-10	92	83	75	67	58	50	42	33	25	17
11-12	8	0								

Word Addition and Subtraction (within 20)

Name:

Solve each problem.

12	14	16	8	16
17	19	13	17	14

1) Vanessa had six books. If she bought eight more at a yard sale how many would she have total?

2) Haley had six DS games. If she bought two more games, how many would she have total?

3) For a party Billy spent eleven dollars on food and five dollars on drinks. How much did Billy spend total?

4) Edward owned nine video games. For his birthday he got five more. How many games did Edward have total?

5) Rachel received fourteen text messages before noon and another three after noon. How many text messages did Rachel receive total?

6) Emily had fifteen pounds of flour. If she bought another four pounds, how many pounds would she have total?

7) While playing a game Mike had fourteen points. If he scored another two points, how many points would he have total?

8) At the zoo Faye took six pictures. If her sister took another six pictures, how many did they take total?

9) Will has ten shirts. Later he bought seven more shirts. How many shirts does Will have total?

10) A clown gave away eight balloons to girls and five balloons to boys. How many balloons did he give away total?

Answers

1. _____
2. _____
3. _____
4. _____
5. _____
6. _____
7. _____
8. _____
9. _____
10. _____

1-10	90	80	70	60	50	40	30	20	10	0

Word Addition and Subtraction (within 20)

Name:

Solve each problem.

1) On Facebook Rachel had eight photos of her friends and five photos of her family. How many photos did she have total?

2) A store sold thirteen cold drinks and four hot drinks. How many drinks did they sell total?

3) A clown gave away eleven balloons to girls and two balloons to boys. How many balloons did he give away total?

4) Lana had five pieces of candy. Her friend gave her four more pieces. How many pieces of candy did Lana have total?

5) Carol had nine pounds of flour. If she bought another four pounds, how many pounds would she have total?

6) Henry was packing up his old toys. He filled nine boxes with action figures and nine boxes with old games. How many boxes did he pack total?

7) At the arcade Mike had won seven tickets. Later he won six more tickets. How many tickets did Mike have total?

8) A pet store had five birds that talked and two that didn't. How many birds did the pet store have total?

9) In the first half of a basketball game Cody scored eight points. In the second half he scored two points. How many points did he score total?

10) Gwen had ten pencils in her desk and five more in her backpack. How many did she have total?

11) Roger had six dollars saved up. After doing some chores his mother gave him another four dollars. How much money does he have total?

12) A grocery store had fourteen bottles of regular soda and two bottles of diet soda. How many bottles did they have total?

Answers

1. _____
2. _____
3. _____
4. _____
5. _____
6. _____
7. _____
8. _____
9. _____
10. _____
11. _____
12. _____

1-10	92	83	75	67	58	50	42	33	25	17
11-12	8	0								

Word Addition and Subtraction (within 20) Name: **Answer Key**

Solve each problem.

1) On Facebook Rachel had eight photos of her friends and five photos of her family. How many photos did she have total? — Add To (Result Unknown)

2) A store sold thirteen cold drinks and four hot drinks. How many drinks did they sell total? — Add To (Result Unknown)

3) A clown gave away eleven balloons to girls and two balloons to boys. How many balloons did he give away total? — Add To (Result Unknown)

4) Lana had five pieces of candy. Her friend gave her four more pieces. How many pieces of candy did Lana have total? — Add To (Result Unknown)

5) Carol had nine pounds of flour. If she bought another four pounds, how many pounds would she have total? — Add To (Result Unknown)

6) Henry was packing up his old toys. He filled nine boxes with action figures and nine boxes with old games. How many boxes did he pack total? — Add To (Result Unknown)

7) At the arcade Mike had won seven tickets. Later he won six more tickets. How many tickets did Mike have total? — Add To (Result Unknown)

8) A pet store had five birds that talked and two that didn't. How many birds did the pet store have total? — Add To (Result Unknown)

9) In the first half of a basketball game Cody scored eight points. In the second half he scored two points. How many points did he score total? — Add To (Result Unknown)

10) Gwen had ten pencils in her desk and five more in her backpack. How many did she have total? — Add To (Result Unknown)

11) Roger had six dollars saved up. After doing some chores his mother gave him another four dollars. How much money does he have total? — Add To (Result Unknown)

12) A grocery store had fourteen bottles of regular soda and two bottles of diet soda. How many bottles did they have total? — Add To (Result Unknown)

Answers

1. 13
2. 17
3. 13
4. 9
5. 13
6. 18
7. 13
8. 7
9. 10
10. 15
11. 10
12. 16

1-10	92	83	75	67	58	50	42	33	25	17
11-12	8	0								

Word Addition and Subtraction (within 20)

Name:

Solve each problem.

9	17	13	18	13
13	10	15	7	13

1) On Facebook Rachel had eight photos of her friends and five photos of her family. How many photos did she have total?

2) A store sold thirteen cold drinks and four hot drinks. How many drinks did they sell total?

3) A clown gave away eleven balloons to girls and two balloons to boys. How many balloons did he give away total?

4) Lana had five pieces of candy. Her friend gave her four more pieces. How many pieces of candy did Lana have total?

5) Carol had nine pounds of flour. If she bought another four pounds, how many pounds would she have total?

6) Henry was packing up his old toys. He filled nine boxes with action figures and nine boxes with old games. How many boxes did he pack total?

7) At the arcade Mike had won seven tickets. Later he won six more tickets. How many tickets did Mike have total?

8) A pet store had five birds that talked and two that didn't. How many birds did the pet store have total?

9) In the first half of a basketball game Cody scored eight points. In the second half he scored two points. How many points did he score total?

10) Gwen had ten pencils in her desk and five more in her backpack. How many did she have total?

Answers

1. _____
2. _____
3. _____
4. _____
5. _____
6. _____
7. _____
8. _____
9. _____
10. _____

1-10	90	80	70	60	50	40	30	20	10	0

Word Addition and Subtraction (within 20)

Name:

Solve each problem.

1) Frank had eight books. During the book fair he bought seven more. How many books did Frank have total?

2) Olivia had six pounds of flour. If she bought another three pounds, how many pounds would she have total?

3) Jerry owned thirteen video games. For his birthday he got four more. How many games did Jerry have total?

4) A grocery store had nine bottles of regular soda and nine bottles of diet soda. How many bottles did they have total?

5) There were thirteen people in line at lunch when six more got in line. How many people were there total in line?

6) At the zoo Amy took seven pictures. If her sister took another three pictures, how many did they take total?

7) A fast food restaurant sold twelve small hotdogs and five large hotdogs. How many hotdogs did they sell total?

8) At the arcade Will had won ten tickets. Later he won seven more tickets. How many tickets did Will have total?

9) Sarah had seven fish and her sister had five fish. How many fish did they have total?

10) A farmer planted three seeds on Wednesday and another two seeds on Thursday. How many seeds did he plant total?

11) A pet store had fourteen kittens. If they got another five kittens, how many would they have total?

12) A clown gave away eleven balloons to girls and eight balloons to boys. How many balloons did he give away total?

Answers

1. _____
2. _____
3. _____
4. _____
5. _____
6. _____
7. _____
8. _____
9. _____
10. _____
11. _____
12. _____

1-10	92	83	75	67	58	50	42	33	25	17
11-12	8	0								

Word Addition and Subtraction (within 20) Name: **Answer Key**

Solve each problem.

1) Frank had eight books. During the book fair he bought seven more. How many books did Frank have total? Add To (Result Unknown)

2) Olivia had six pounds of flour. If she bought another three pounds, how many pounds would she have total? Add To (Result Unknown)

3) Jerry owned thirteen video games. For his birthday he got four more. How many games did Jerry have total? Add To (Result Unknown)

4) A grocery store had nine bottles of regular soda and nine bottles of diet soda. How many bottles did they have total? Add To (Result Unknown)

5) There were thirteen people in line at lunch when six more got in line. How many people were there total in line? Add To (Result Unknown)

6) At the zoo Amy took seven pictures. If her sister took another three pictures, how many did they take total? Add To (Result Unknown)

7) A fast food restaurant sold twelve small hotdogs and five large hotdogs. How many hotdogs did they sell total? Add To (Result Unknown)

8) At the arcade Will had won ten tickets. Later he won seven more tickets. How many tickets did Will have total? Add To (Result Unknown)

9) Sarah had seven fish and her sister had five fish. How many fish did they have total? Add To (Result Unknown)

10) A farmer planted three seeds on Wednesday and another two seeds on Thursday. How many seeds did he plant total? Add To (Result Unknown)

11) A pet store had fourteen kittens. If they got another five kittens, how many would they have total? Add To (Result Unknown)

12) A clown gave away eleven balloons to girls and eight balloons to boys. How many balloons did he give away total? Add To (Result Unknown)

Answers

1. 15
2. 9
3. 17
4. 18
5. 19
6. 10
7. 17
8. 17
9. 12
10. 5
11. 19
12. 19

1-10	92	83	75	67	58	50	42	33	25	17
11-12	8	0								

Word Addition and Subtraction (within 20)

Name:

Solve each problem.

18	9	17	5	17
10	15	12	17	19

1) Frank had eight books. During the book fair he bought seven more. How many books did Frank have total?

2) Olivia had six pounds of flour. If she bought another three pounds, how many pounds would she have total?

3) Jerry owned thirteen video games. For his birthday he got four more. How many games did Jerry have total?

4) A grocery store had nine bottles of regular soda and nine bottles of diet soda. How many bottles did they have total?

5) There were thirteen people in line at lunch when six more got in line. How many people were there total in line?

6) At the zoo Amy took seven pictures. If her sister took another three pictures, how many did they take total?

7) A fast food restaurant sold twelve small hotdogs and five large hotdogs. How many hotdogs did they sell total?

8) At the arcade Will had won ten tickets. Later he won seven more tickets. How many tickets did Will have total?

9) Sarah had seven fish and her sister had five fish. How many fish did they have total?

10) A farmer planted three seeds on Wednesday and another two seeds on Thursday. How many seeds did he plant total?

Answers

1. _____
2. _____
3. _____
4. _____
5. _____
6. _____
7. _____
8. _____
9. _____
10. _____

1-10	90	80	70	60	50	40	30	20	10	0

Word Addition and Subtraction (within 20)

Name:

Solve each problem.

1) Frank was playing basketball with his friend. Frank scored nine points and his friend scored six points. How many points did they score total?

2) A fast food restaurant sold seven small hotdogs and two large hotdogs. How many hotdogs did they sell total?

3) A store sold fifteen cold drinks and four hot drinks. How many drinks did they sell total?

4) Luke was packing up his old toys. He filled nine boxes with action figures and eight boxes with old games. How many boxes did he pack total?

5) Adam owned four video games. For his birthday he got three more. How many games did Adam have total?

6) On Facebook Amy had eleven photos of her friends and six photos of her family. How many photos did she have total?

7) Nancy had six DS games. If she bought five more games, how many would she have total?

8) While playing a game Will had nine points. If he scored another three points, how many points would he have total?

9) For Halloween Cody got eight pounds of candy and Sarah got two pounds of candy. What is the combined weight they received?

10) Gwen had six pencils in her desk and two more in her backpack. How many did she have total?

11) Roger had three dollars saved up. After doing some chores his mother gave him another two dollars. How much money does he have total?

12) Robin spent three minutes drawing at school and two minutes drawing at home. How many minutes total did she spend drawing?

Answers

1. _____
2. _____
3. _____
4. _____
5. _____
6. _____
7. _____
8. _____
9. _____
10. _____
11. _____
12. _____

1-10	92	83	75	67	58	50	42	33	25	17
11-12	8	0								

Word Addition and Subtraction (within 20) Name: **Answer Key**

Solve each problem.

1) Frank was playing basketball with his friend. Frank scored nine points and his friend scored six points. How many points did they score total? Add To (Result Unknown)

2) A fast food restaurant sold seven small hotdogs and two large hotdogs. How many hotdogs did they sell total? Add To (Result Unknown)

3) A store sold fifteen cold drinks and four hot drinks. How many drinks did they sell total? Add To (Result Unknown)

4) Luke was packing up his old toys. He filled nine boxes with action figures and eight boxes with old games. How many boxes did he pack total? Add To (Result Unknown)

5) Adam owned four video games. For his birthday he got three more. How many games did Adam have total? Add To (Result Unknown)

6) On Facebook Amy had eleven photos of her friends and six photos of her family. How many photos did she have total? Add To (Result Unknown)

7) Nancy had six DS games. If she bought five more games, how many would she have total? Add To (Result Unknown)

8) While playing a game Will had nine points. If he scored another three points, how many points would he have total? Add To (Result Unknown)

9) For Halloween Cody got eight pounds of candy and Sarah got two pounds of candy. What is the combined weight they received? Add To (Result Unknown)

10) Gwen had six pencils in her desk and two more in her backpack. How many did she have total? Add To (Result Unknown)

11) Roger had three dollars saved up. After doing some chores his mother gave him another two dollars. How much money does he have total? Add To (Result Unknown)

12) Robin spent three minutes drawing at school and two minutes drawing at home. How many minutes total did she spend drawing? Add To (Result Unknown)

Answers

1. 15
2. 9
3. 19
4. 17
5. 7
6. 17
7. 11
8. 12
9. 10
10. 8
11. 5
12. 5

1-10	92	83	75	67	58	50	42	33	25	17
11-12	8	0								

Word Addition and Subtraction (within 20)

Name:

Solve each problem.

7	17	19	9	17
15	8	11	12	10

1) Frank was playing basketball with his friend. Frank scored nine points and his friend scored six points. How many points did they score total?

2) A fast food restaurant sold seven small hotdogs and two large hotdogs. How many hotdogs did they sell total?

3) A store sold fifteen cold drinks and four hot drinks. How many drinks did they sell total?

4) Luke was packing up his old toys. He filled nine boxes with action figures and eight boxes with old games. How many boxes did he pack total?

5) Adam owned four video games. For his birthday he got three more. How many games did Adam have total?

6) On Facebook Amy had eleven photos of her friends and six photos of her family. How many photos did she have total?

7) Nancy had six DS games. If she bought five more games, how many would she have total?

8) While playing a game Will had nine points. If he scored another three points, how many points would he have total?

9) For Halloween Cody got eight pounds of candy and Sarah got two pounds of candy. What is the combined weight they received?

10) Gwen had six pencils in her desk and two more in her backpack. How many did she have total?

Answers

1. _____
2. _____
3. _____
4. _____
5. _____
6. _____
7. _____
8. _____
9. _____
10. _____

1-10	90	80	70	60	50	40	30	20	10	0